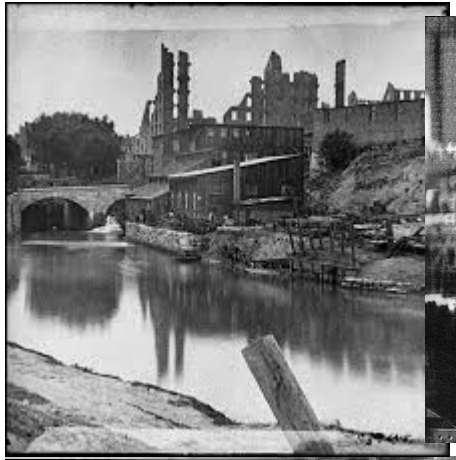

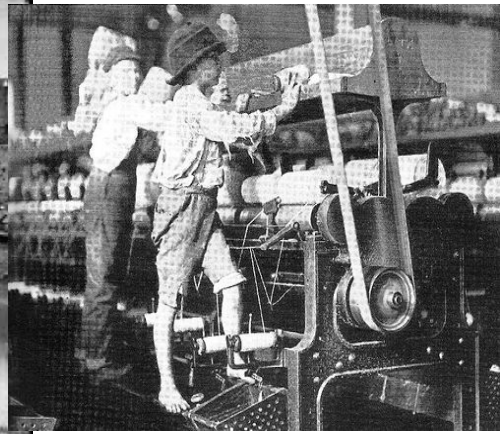

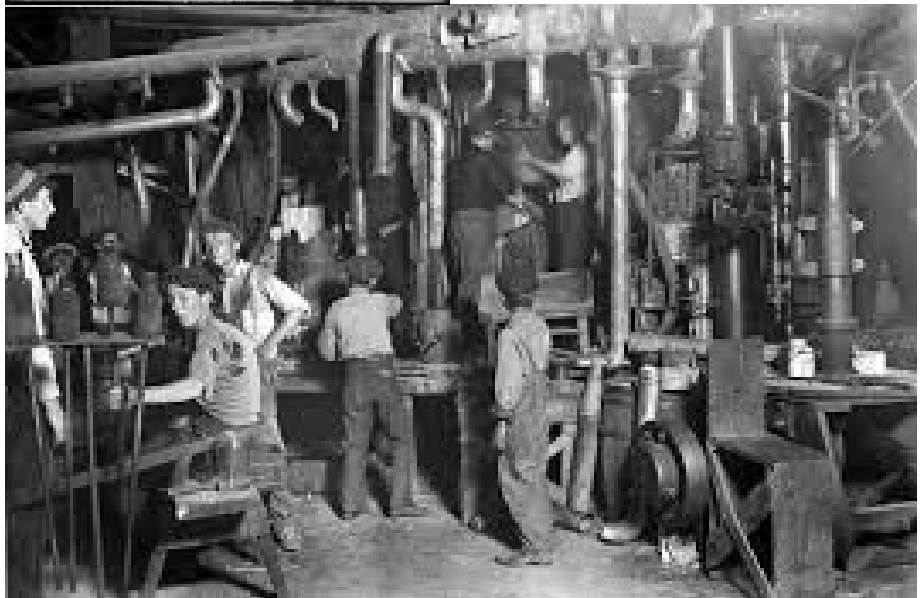

Industrialization and Urbanization

1800s

1.

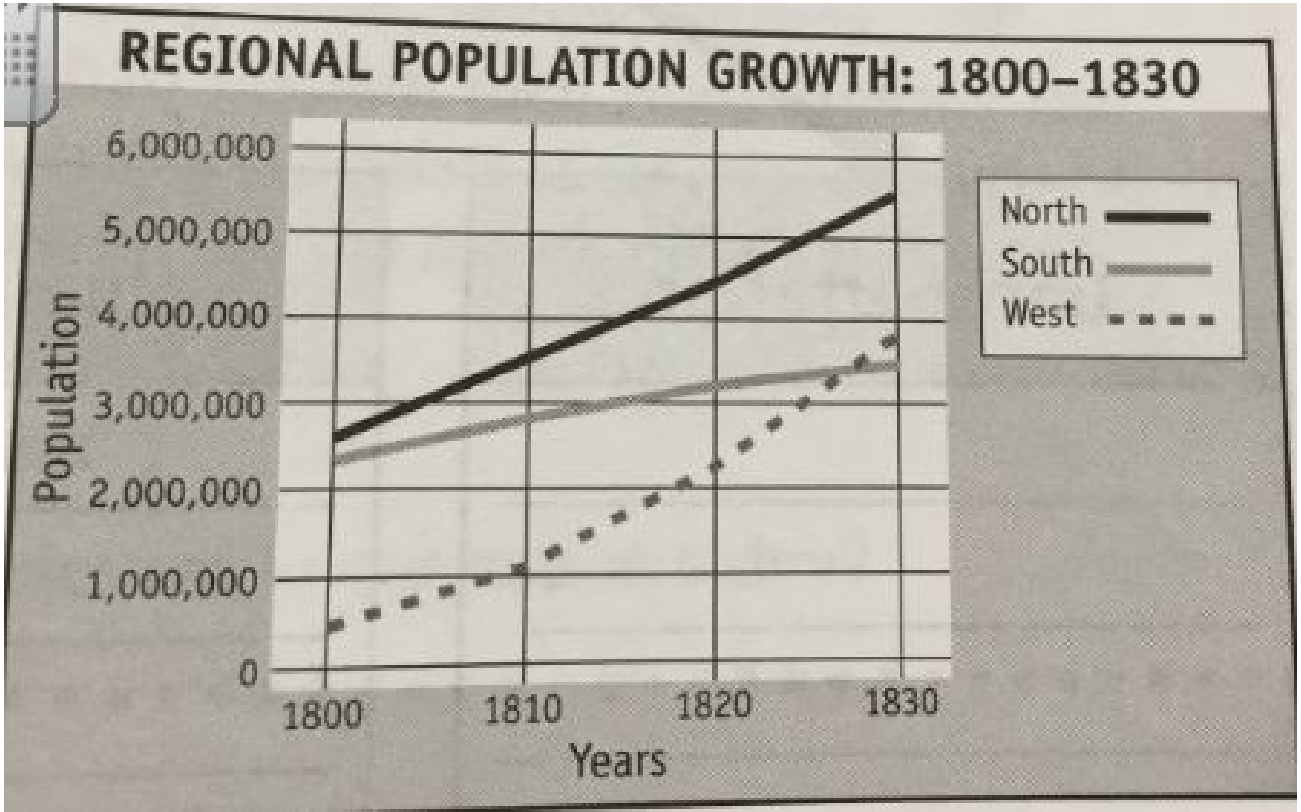

What was the population growth of the North, South, and West?
2. Which region grew the least?

What factors do you think contributed to these trends?

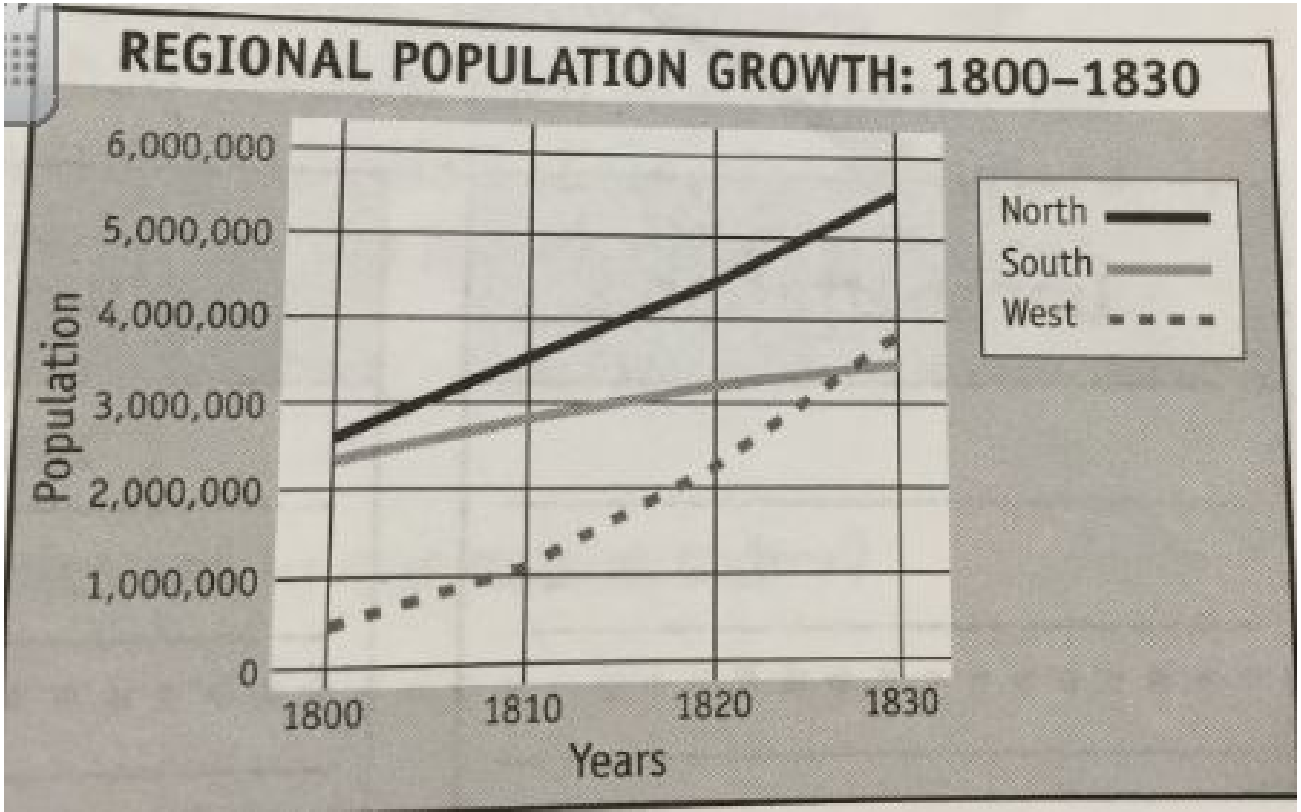

Before we read→ Here are important terms to know

The **Industrial Revolution** was the shift to factories due to an increase in technology and inventions

Urbanization- increased percentage of people move to cities and suburbs in order to make money in the factories

Essential Question

Why did factories and urbanization increase in America?

Read TEKS pg 176-177

Answer the corresponding questions on your handout

HIT LIST

Paragraph 1- What are the 3 basic economic questions?

Paragraph 2- Why do people invest money?

Paragraph 3- Why do consumers want choice?

Paragraph 4- Why did America have the freest economy in the world?

Inventions

Lowell System

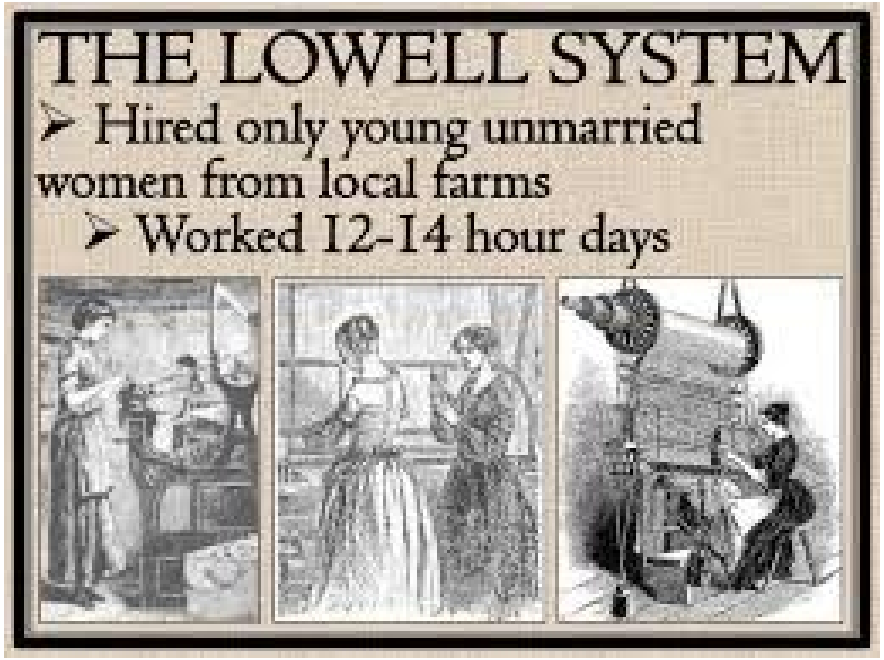

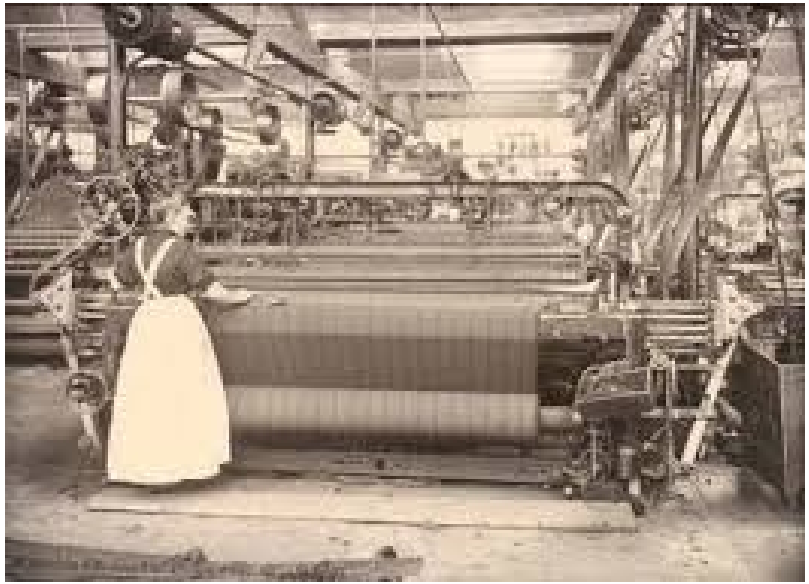

Cotton Gin

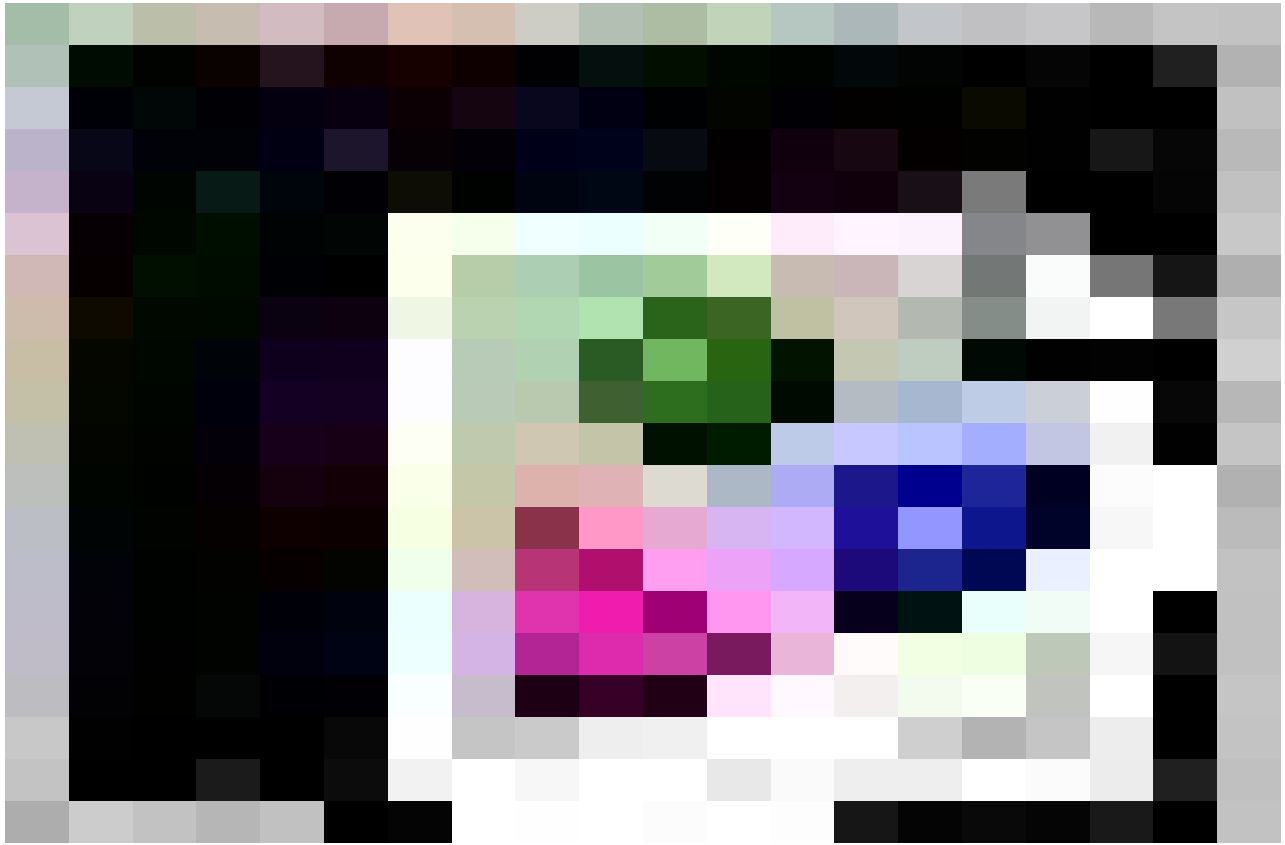

Interchangeable Parts

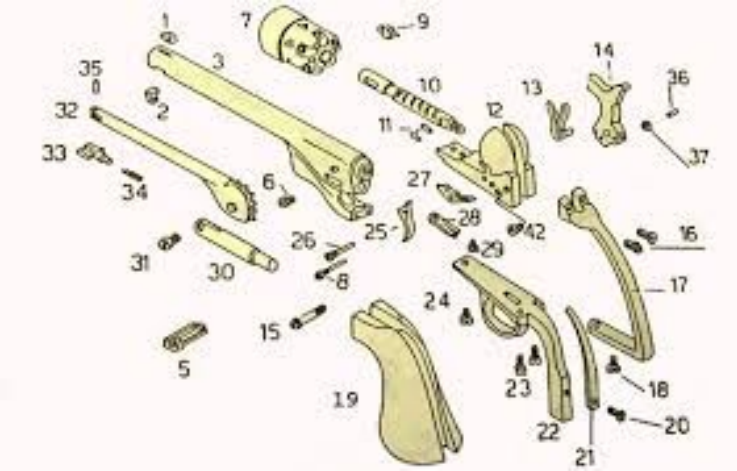

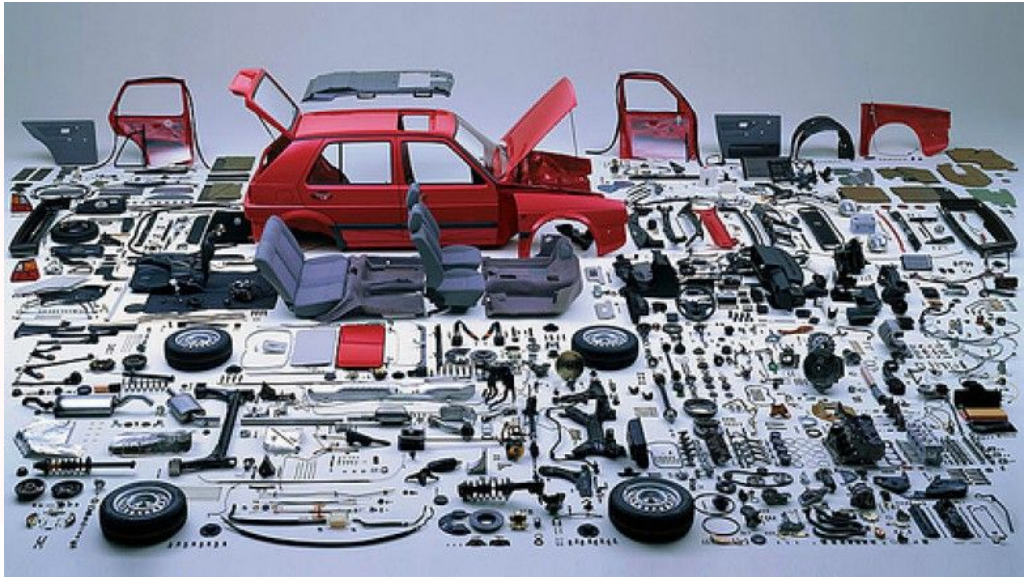

Railroads

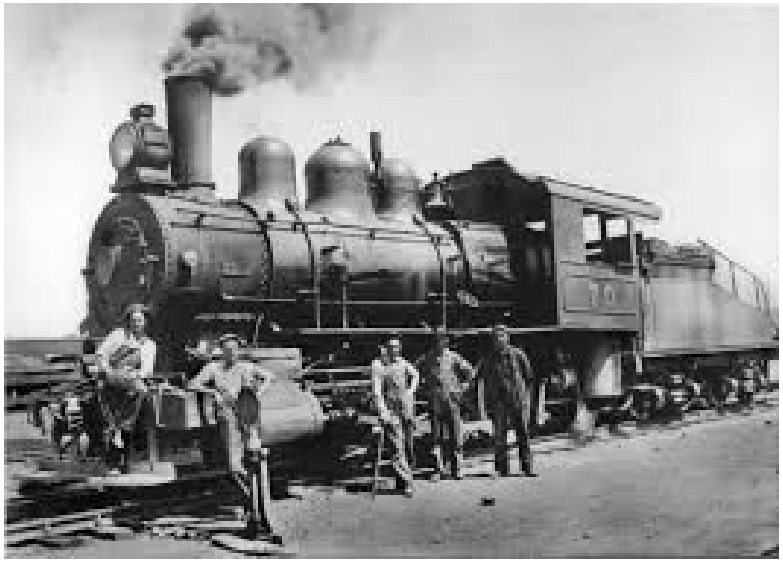

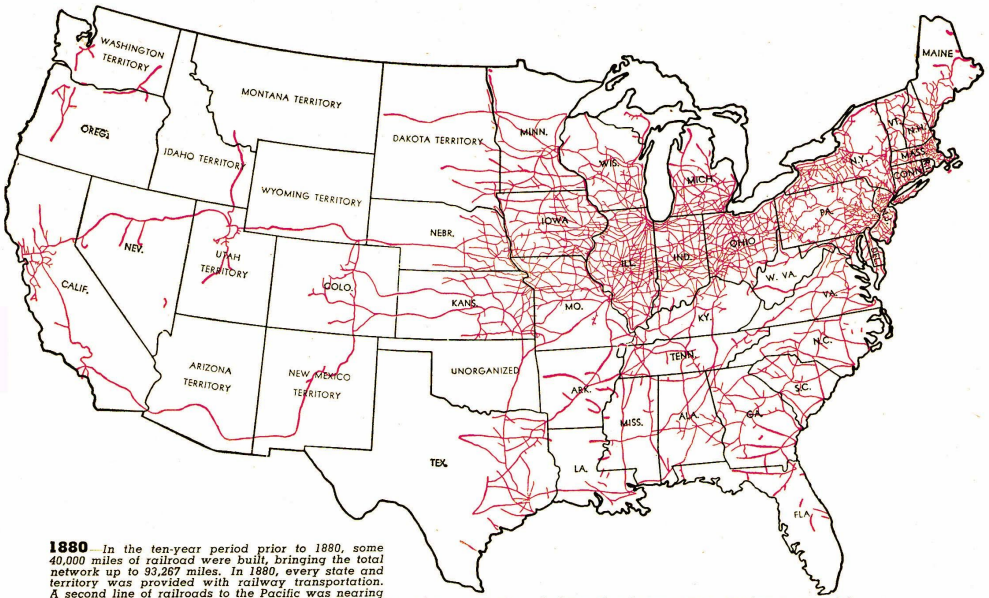

1880—*In the ten-year period prior to 1880, some 40,000 miles of railroad were built, bringing the total network up to 93,267 miles. In 1880, every state and territory was provided with railway transportation. A second line of railroads to the Pacific was nearing completion, and other transcontinental railroads were under construction. Railway development was exerting a powerful influence upon immigration and agricultural and industrial growth throughout the country.*

Steamboat/Steam Engine

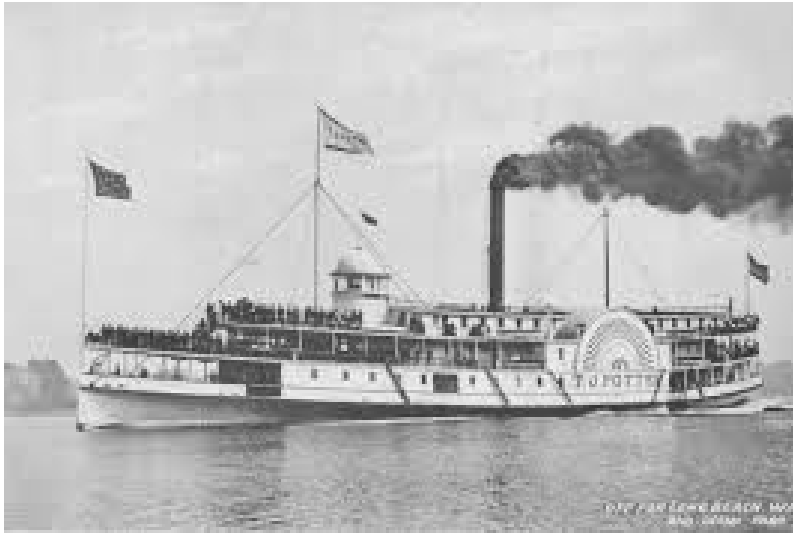

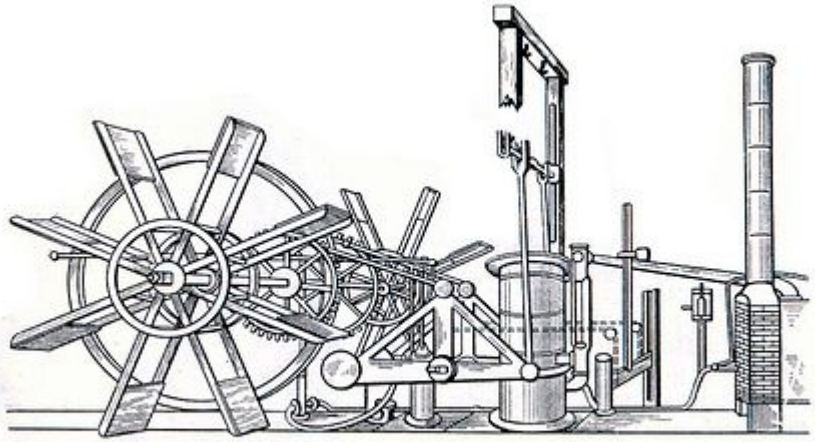

Erie Canal

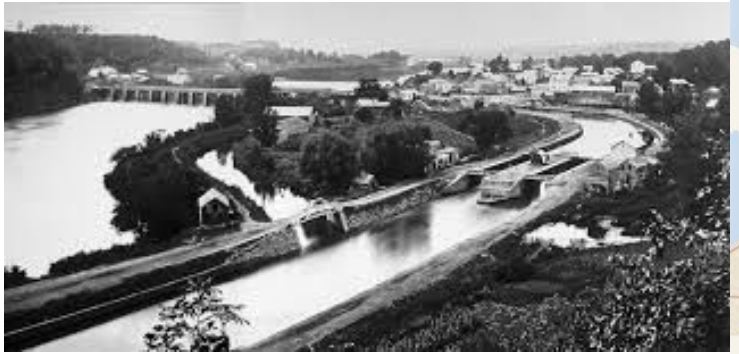

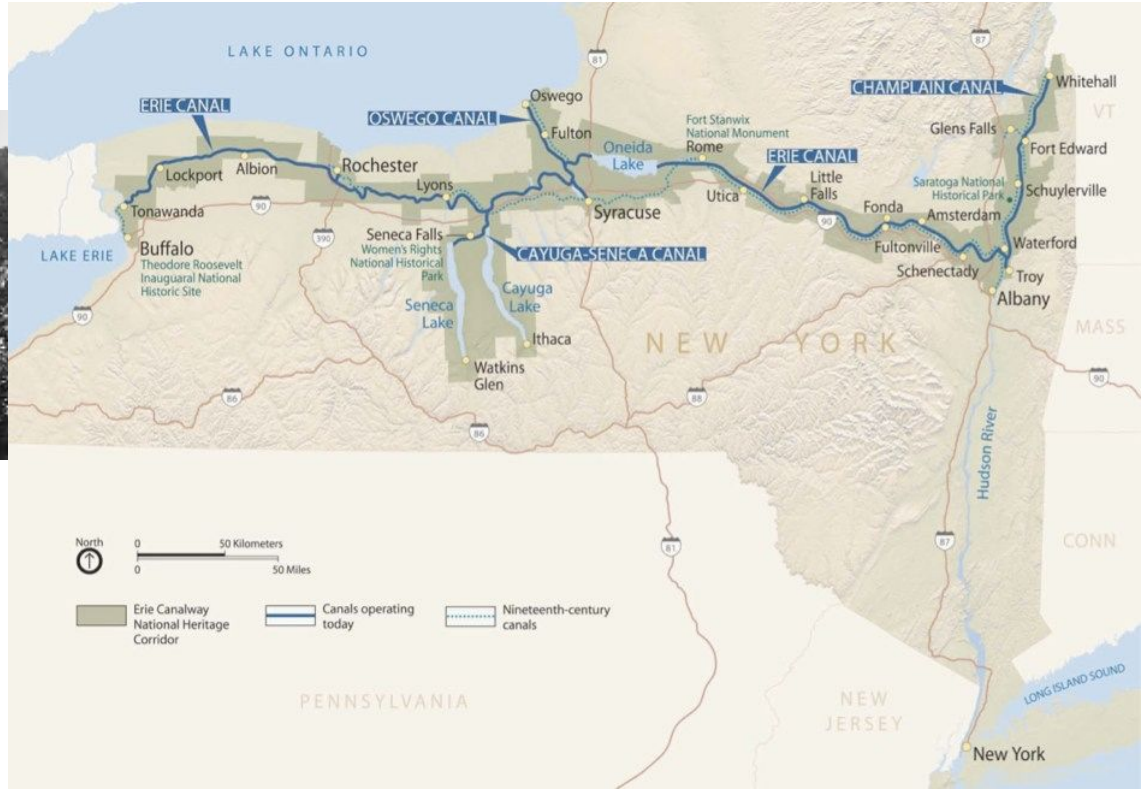
LAKE ONTARIO
ERIE CANAL
OSWEGO CANAL
CHAMPLAIN CANAL
ERIE CANAL
CAYUGA-SENECA CANAL
Oswego
Fulton
Oneida Lake
Fort Stanwix National Monument
Rome
Whitehall
VT
Glens Falls
Fort Edward
Lockport
Albion
Rochester
Lyons
Little Falls
Utica
Saratoga National Historical Park
Schuylerville
Tonawanda
Syracuse
Fonda
Amsterdam
LAKE ERIE
Buffalo
Theodore Roosevelt Inauguaral National Historic Site
Seneca Falls
Women's Rights National Historical Park
Fultonville
Waterford
Schenectady
Troy
Albany
Cayuga Lake
Seneca Lake
Ithaca
Watkins Glen
NEW YORK
MASS
Hudson River
CONN
North
0
50 Kilometers
0
50 Miles
Erie Canalway National Heritage Corridor
Canals operating today
Nineteenth-century canals
PENNSYLVANIA
NEW JERSEY
LONG ISLAND SOUND
New York